GCE AS/A level

1202/01

GEOGRAPHY G2

CHANGING HUMAN ENVIRONMENTS

P.M. TUESDAY, 24 May 2011

1½ hours

1202
010001

ADDITIONAL MATERIALS

In addition to this examination paper you will need **one** 12 page answer booklet.

INSTRUCTIONS TO CANDIDATES

Use black ink or black ball-point pen.

Answer **all** questions.

Write your answers in the separate answer book provided.

Write your name, centre number and candidate number in the spaces at the top of the answer book.

INFORMATION FOR CANDIDATES

Each question carries **25** marks.

The number of marks is given in brackets at the end of each question or part-question.

You are reminded of the need for good English and orderly, clear presentation in your answers. Assessment will take into account the quality of written communication used in your answers.

THIS PAPER REQUIRES THAT YOU MAKE THE FULLEST POSSIBLE USE OF APPROPRIATE EXAMPLES IN SUPPORT OF YOUR ANSWERS. SKETCH-MAPS AND DIAGRAMS SHOULD BE INCLUDED WHERE RELEVANT.

G2 - CHANGING HUMAN ENVIRONMENTS

Answer **all** *questions.*

Make the fullest possible use of examples in support of your answers.

Figure 1: Country of origin of asylum seekers in 2008

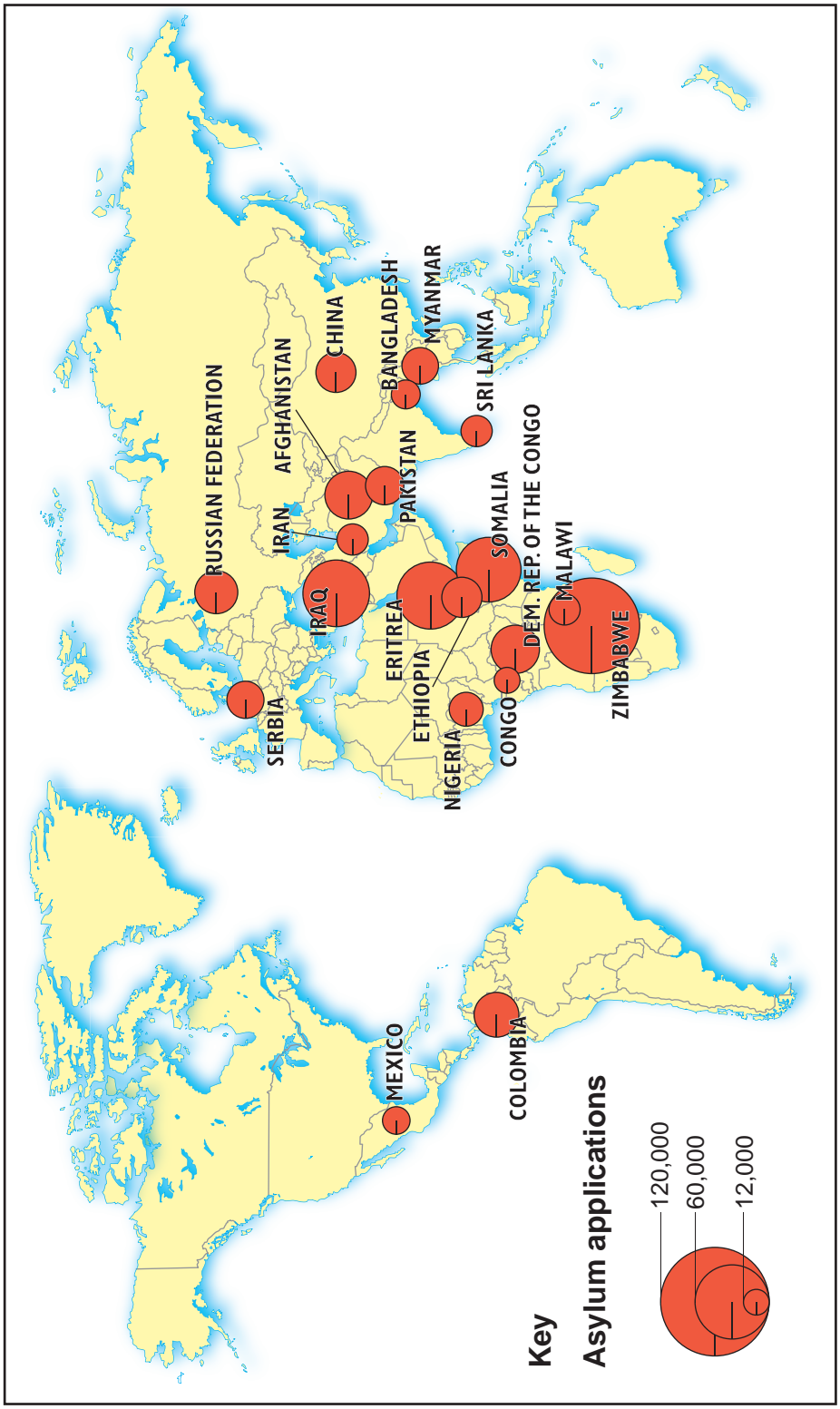

Note: The country of origin is shown if the total number of asylum applications lodged by its citizens exceeded 10,000 during 2008.

Source: *http://www.unhcr.org*

1. *(a)* Use information from **Figure 1** to describe the global pattern of the origins of asylum seekers. [5]

(b) Explain why refugees and asylum seekers enter countries with developed economies. [10]

(c) Describe and explain why countries have different gender structures. [10]

1202
010003

Figure 2: The changing village

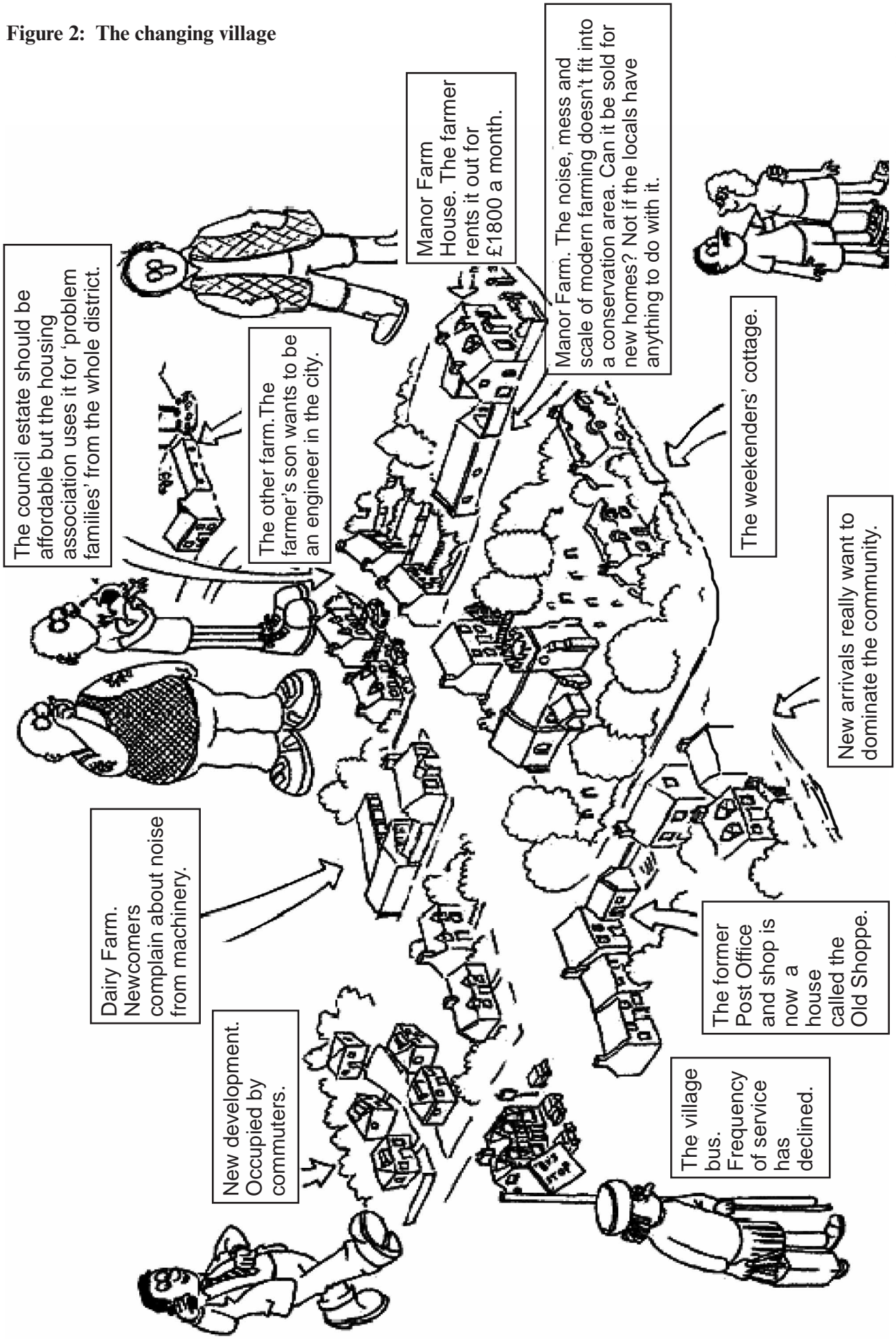

Source: *http://www.stets.ac.uk/images2.html*

2. *(a)* Use information from **Figure 2** to describe how rural settlements are changing. [5]

(b) Evaluate the impact of changes in the rural-urban fringe. [10]

(c) Describe and explain one or more of the issues facing **either** the CBD **or** the inner city. [10]

Figure 3: 1:25 000 Ordnance Survey map extract

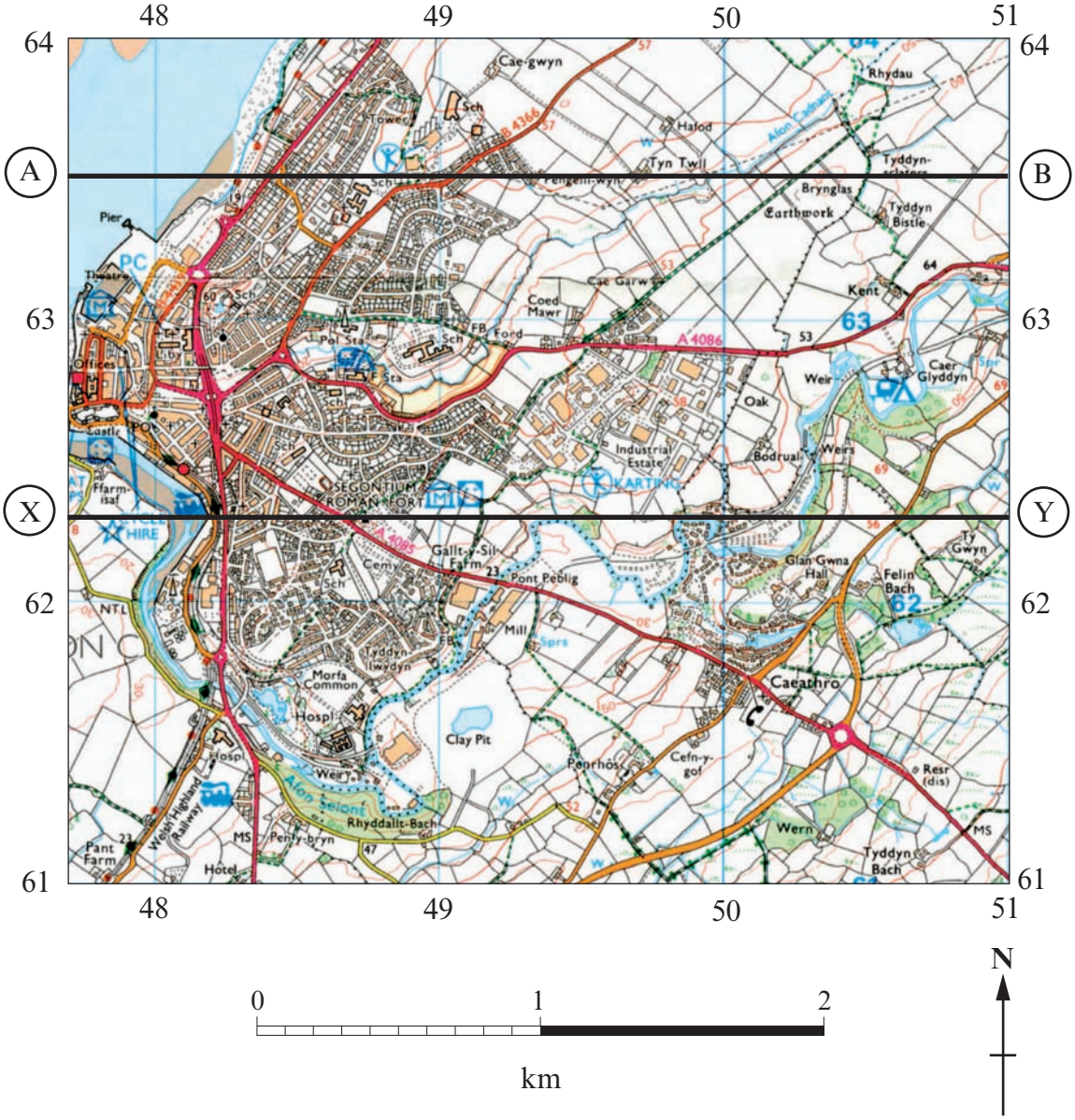

3. *(a)* Describe land use changes from west to east along the transect belt ABXY shown in **Figure 3**. [7]

(b) Identify one or more sources of information, other than 1:25 000 Ordnance Survey maps, that could be used to study land use. Give reasons for your choice(s). [8]

(c) Evaluate methods used to present information in your investigation into a changing human environment. [10]

You should state clearly the question that you have investigated.

Explorer™ series (1:25 000 scale)

Explorer Map symbols

ROADS AND PATHS

Not necessarily rights of way

- M1 or A6(M) — Motorway; Service Area; 7 Junction Number
- A 35 — Dual carriageway
- A 31(T) or A35 — Trunk or Main road
- B 3074 — Secondary road
- Narrow road with passing places
- Road under construction
- Road generally more than 4 m wide
- Road generally less than 4 m wide
- Other road, drive or track, fenced and unfenced
- Gradient: steeper than 20% (1 in 5); 14% (1 in 7) to 20% (1 in 5)
- Ferry — (V) Vehicle; (P) Passenger
- Path

RAILWAYS

- Multiple track / Single track — Standard gauge
- Narrow gauge / Light Rapid Transit System with station
- Road over; road under; level crossing
- Cutting; tunnel; embankment
- Station, open to passengers; siding

TOURIST AND LEISURE INFORMATION

- Building of historic interest
- Cadw (Welsh heritage)
- Camp site
- Caravan site
- Camping and caravan site
- Castle / fort
- Cathedral / Abbey
- Country park
- Cycle trail
- English Heritage property
- Fishing
- Forestry Commission visitor centre
- Garden / arboretum
- Golf course or links
- Information centre
- Information centre, seasonal
- Horse riding
- Museum
- Nature reserve
- National Trust property
- Other tourist feature
- Parking
- Park and ride, all year / seasonal
- Picnic site
- Preserved railway
- Public Convenience
- Public house/s
- Recreation / leisure / sports centre
- Slipway
- Telephone (public / motoring organisation / emergency)
- Theme / pleasure park
- Viewpoint
- Visitor centre
- National Park Information Point
- Walks / trails
- Water activites

GENERAL FEATURES

- Gravel pit
- Sand pit
- Other pit or quarry
- Landfill site or slag heap
- Current or former Place of worship — with tower / with spire, minaret, or dome
- Place of worship
- Building; important building
- Glasshouse
- Youth hostel
- Bunkhouse/camping barn/ other hostel (selected areas only)
- Bus or coach station
- Lighthouse; disused lighthouse;
- Beacon
- Triangulation pillar
- Mast
- Windmill; with or without sails
- Wind pump; wind generator
- pylon pole — Electricity transmission line
- Slopes

BP	Boundary post
BS	Boundary stone
CH	Clubhouse
FB	Footbridge
MP; MS	Milepost; milestone
Mon	Monument
PO	Post office (selected areas only)
Pol Sta	Police station (selected areas only)
Sch	School
TH	Town Hall
NTL	Normal tidal limit
W; Spr	Well; spring

HEIGHTS AND NATURAL FEATURES

- 52 · Ground survey height
- 284 · Air survey height

Surface heights are to the nearest metre above mean sea level. Heights shown close to a triangulation pillar refer to the ground level height at the pillar and not necessarily at the summit

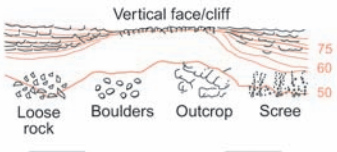

- Water
- Mud
- Sand; sand and shingle

VEGETATION

Vegetation limits are defined by positioning of symbols

- Coniferous trees
- Non-coniferous trees
- Coppice
- Orchard
- Scrub
- Bracken, heath or rough grassland
- Marsh, reeds or saltings.